9 by 9 Masyu (Medium No. 21 and 22)

Draw a single continuous loop that passes through all circles once. The loop may not cross itself and passes circles horizontally or vertically. You must pass straight through white circles, but the loop must make a 90 degree turn in the next cell or the cell before. In dark circles the loops must make a 90 degree turn, but must pass straight through the next cell or the one before.

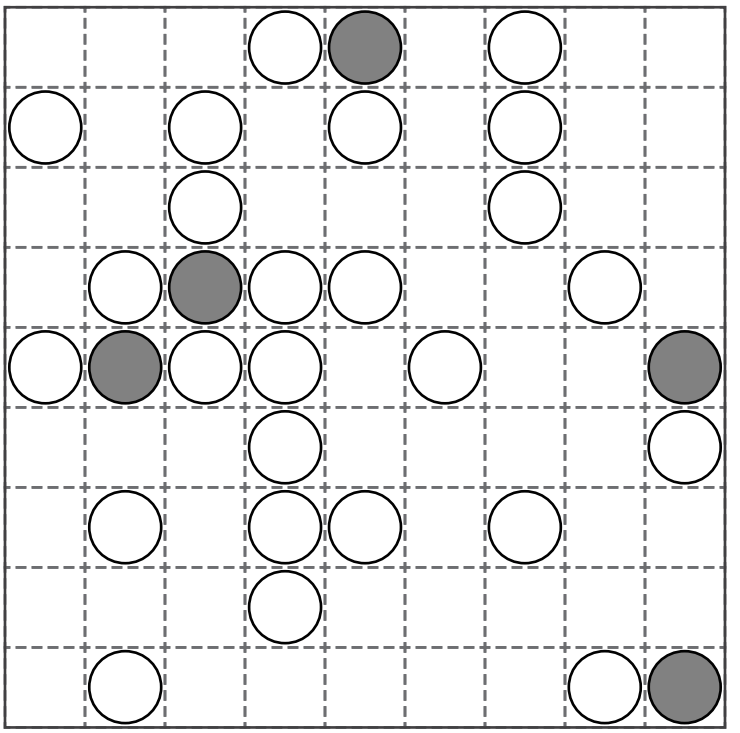

0909 Masyu Medium 21

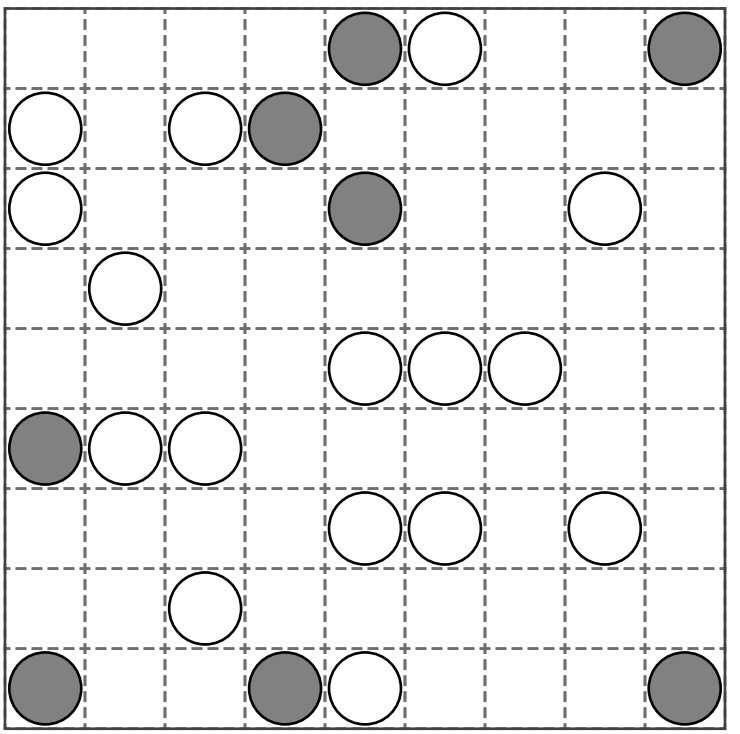

0909 Masyu Medium 22

copyright: www.puzzlesandbrains.com

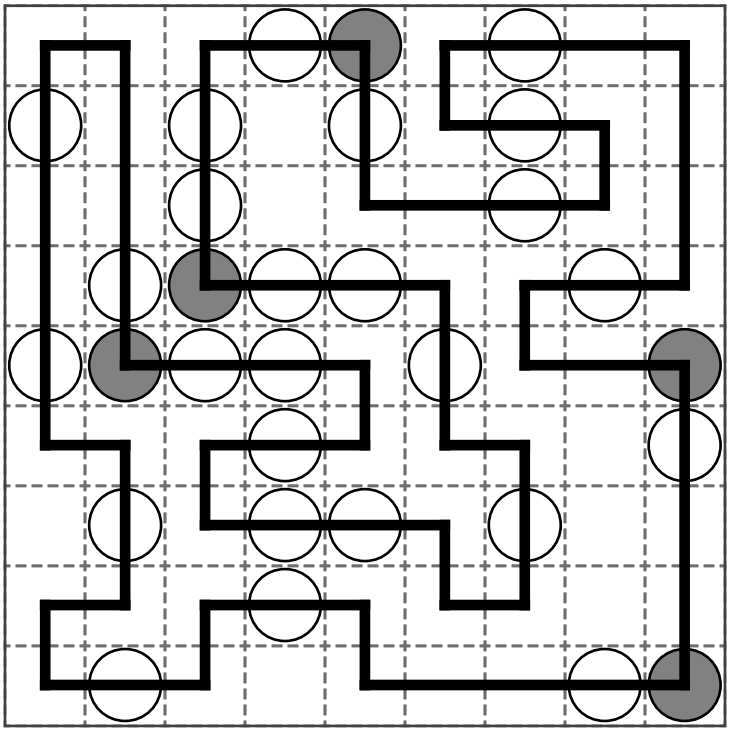

0909 Masyu Medium 21

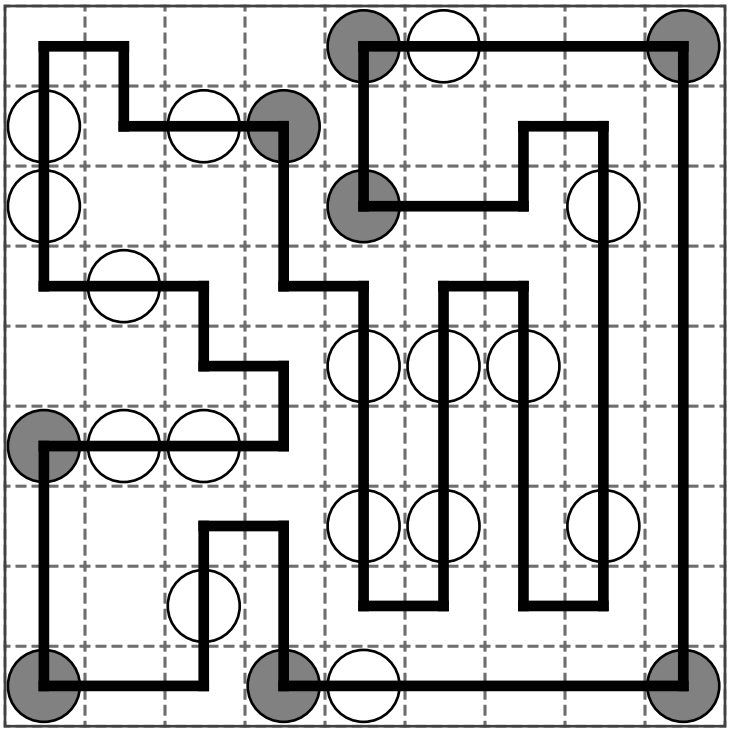

0909 Masyu Medium 22